ELEC 320

Time Domain and Frequency Domain for Signals

Time Domain | **Frequency Domain**

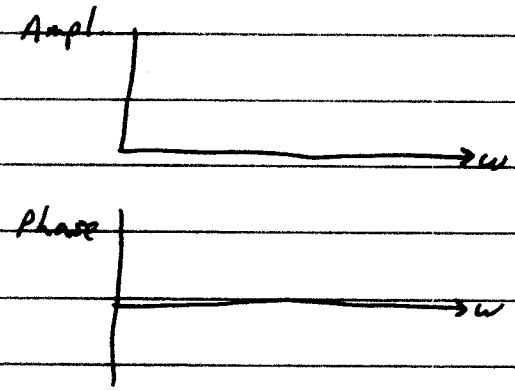

$f(t) = 7\cos(10t + 35°) + 3\cos(20t - 90°)$

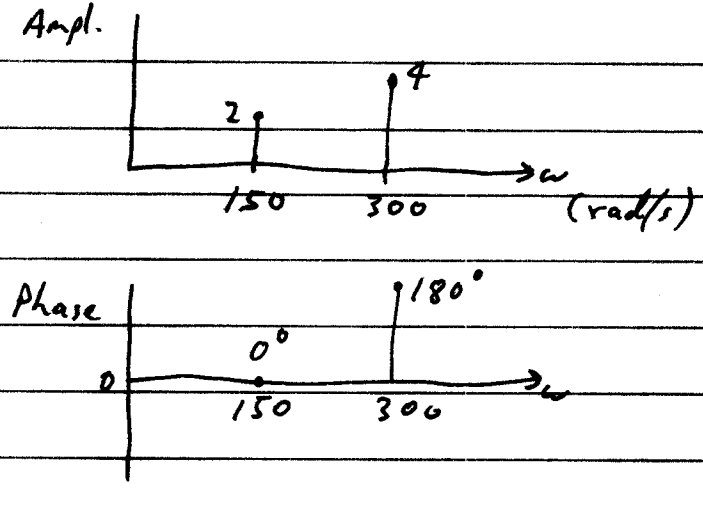

$f(t) =$

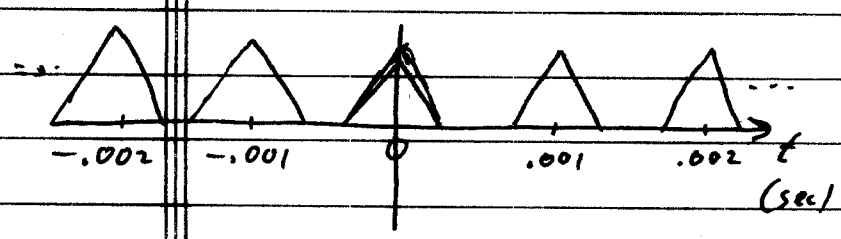

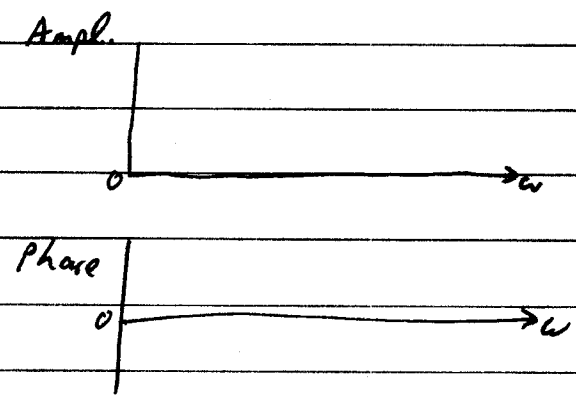

What frequency components will be required for the following <u>periodic</u> time signal?

Period = _____